Halloweenmatte

Problemlösning

med

halloweentema

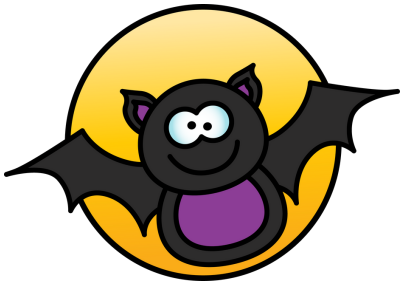

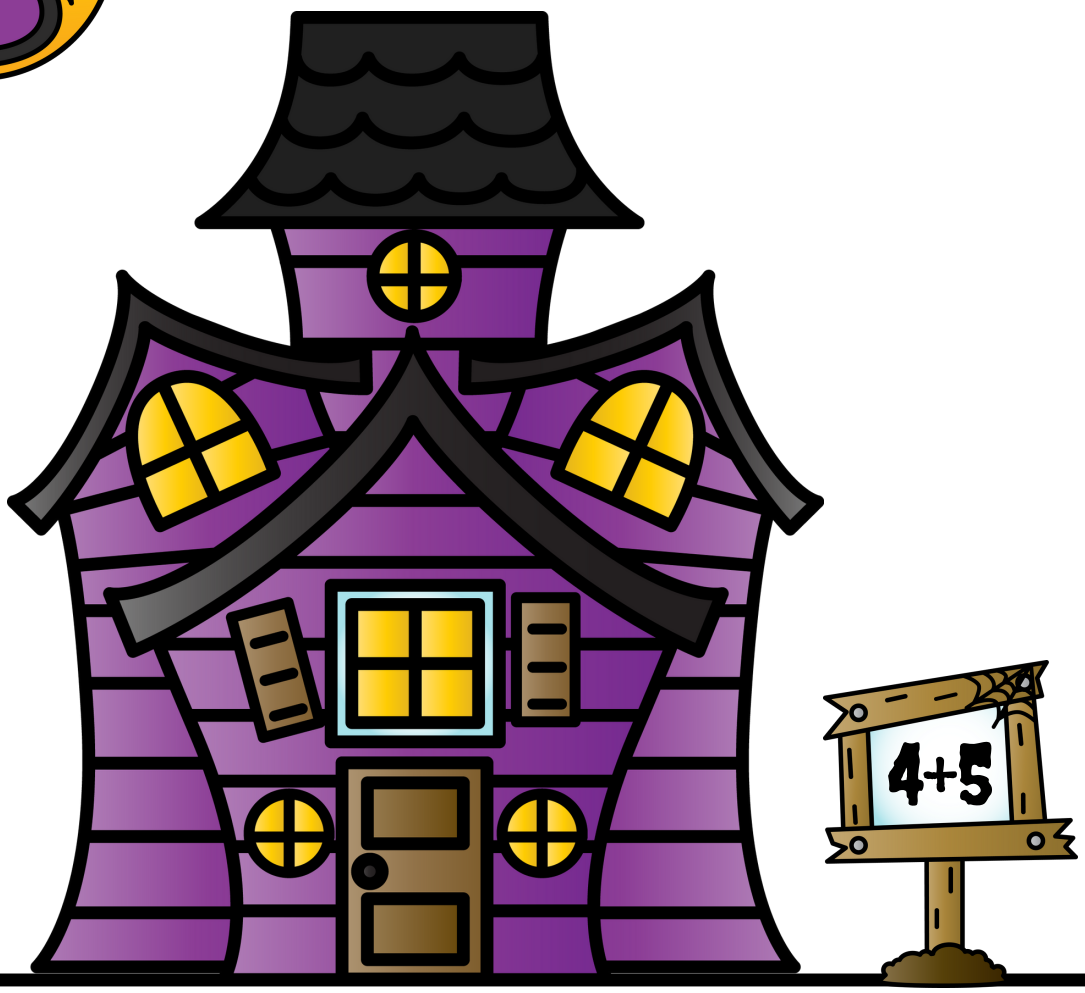

Färglägg spökena med samma summa i samma färg.

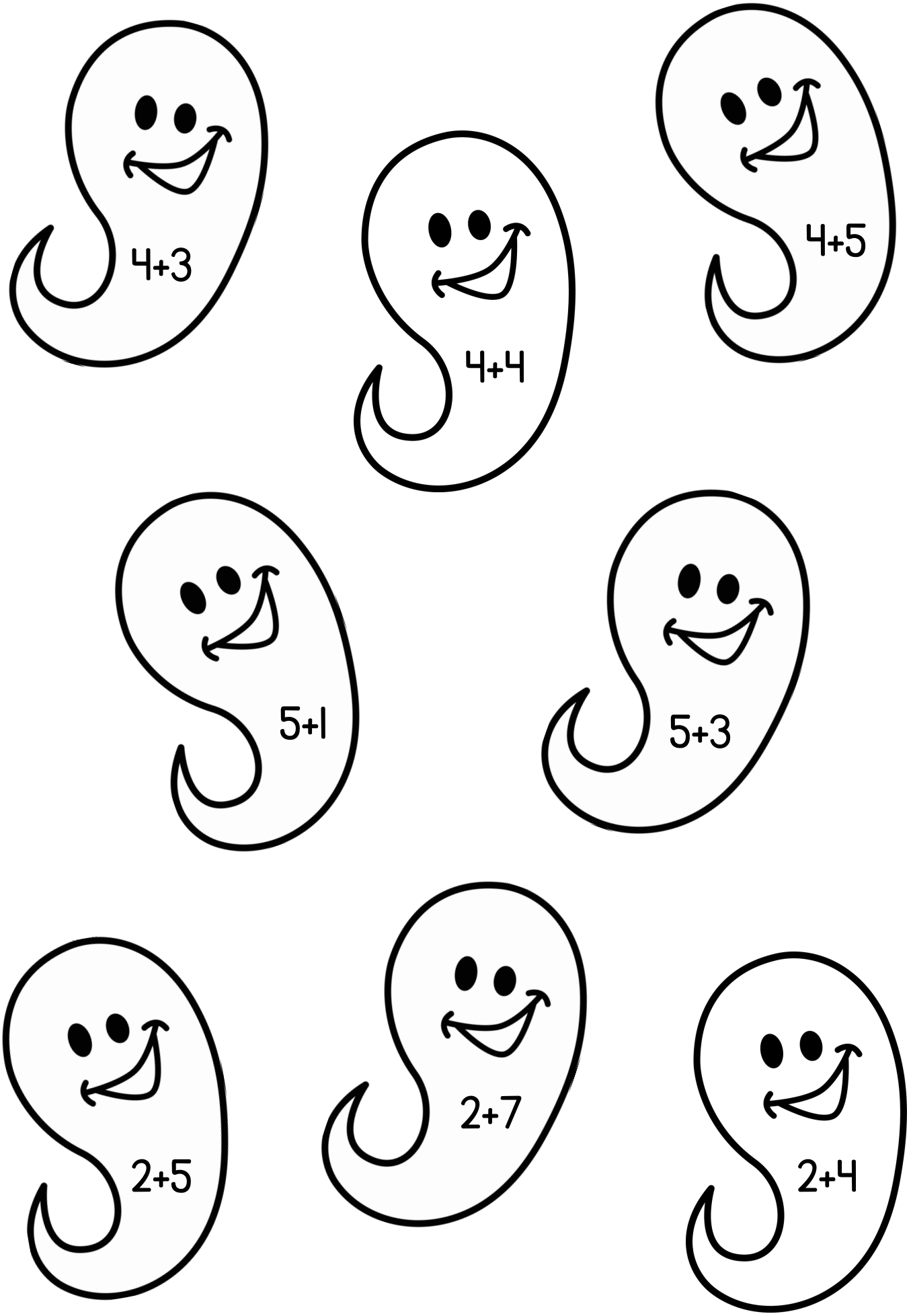

Räkna och måla

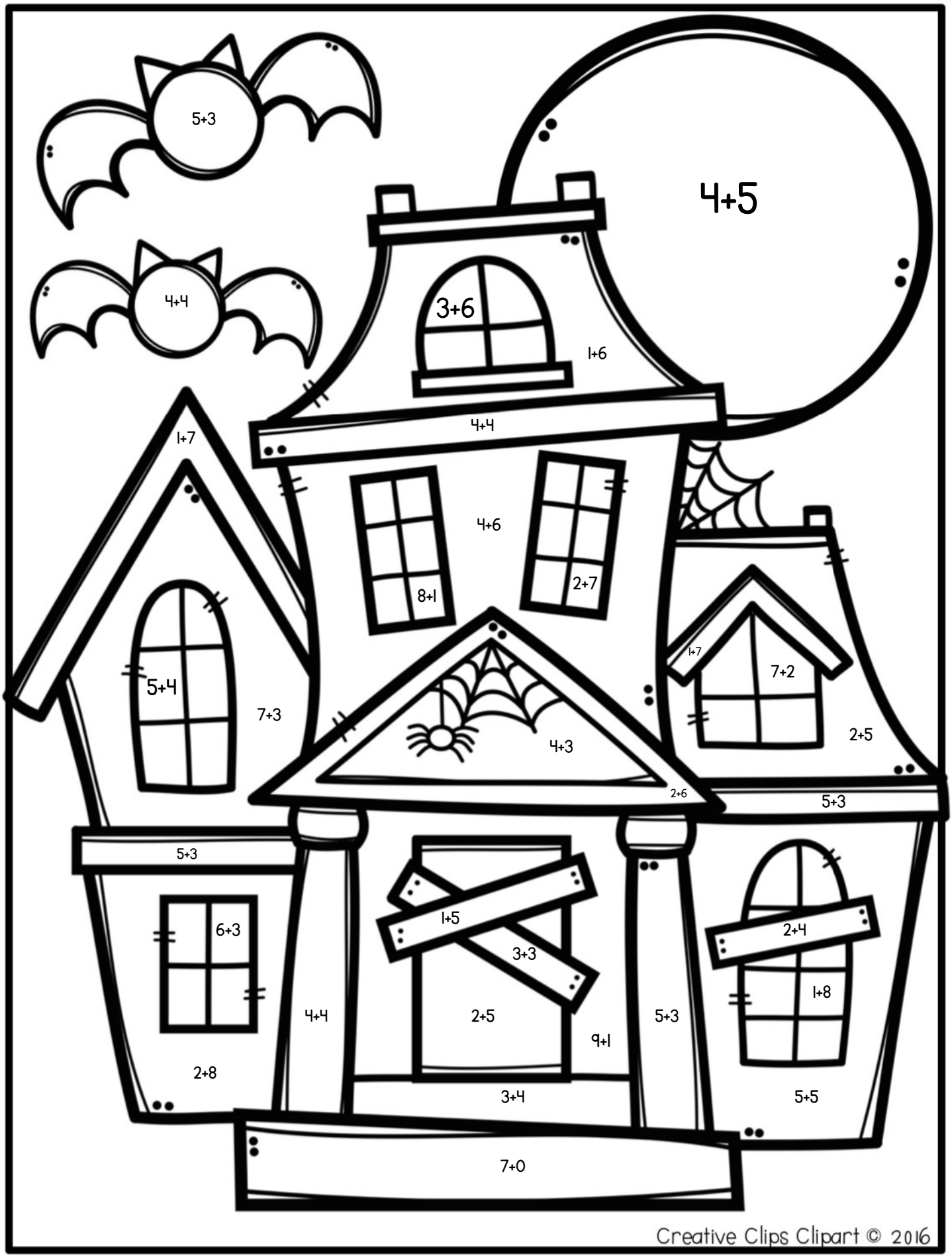

10 8 6

9 7

PROBLEMLÖSNING

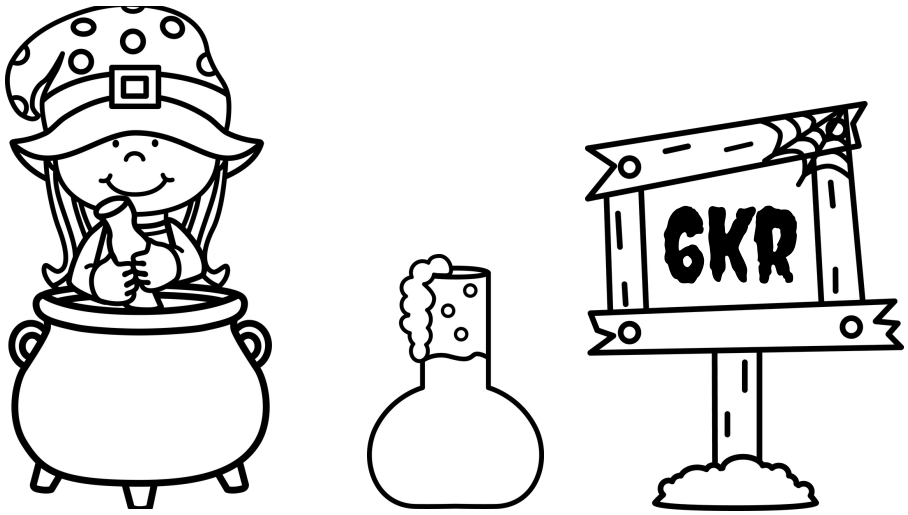

Häxan Clara säljer sin häxbrygd. En flaska kostar 6kr. Hur mycket kostar 5 flaskor?

Visa hur du löser uppgiften.

PROBLEMLÖSNING

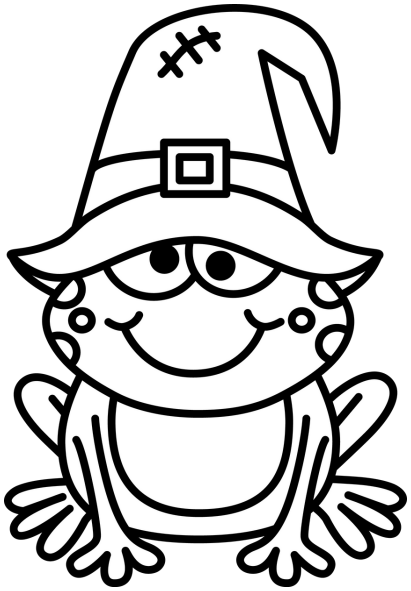

12 grodor hoppar omkring i träsket. Hälften av de har hattar på sig. Det är lika många lila som svarta hattar. Hur många grodor har svart hatt på sig?

Visa hur du löser uppgiften.

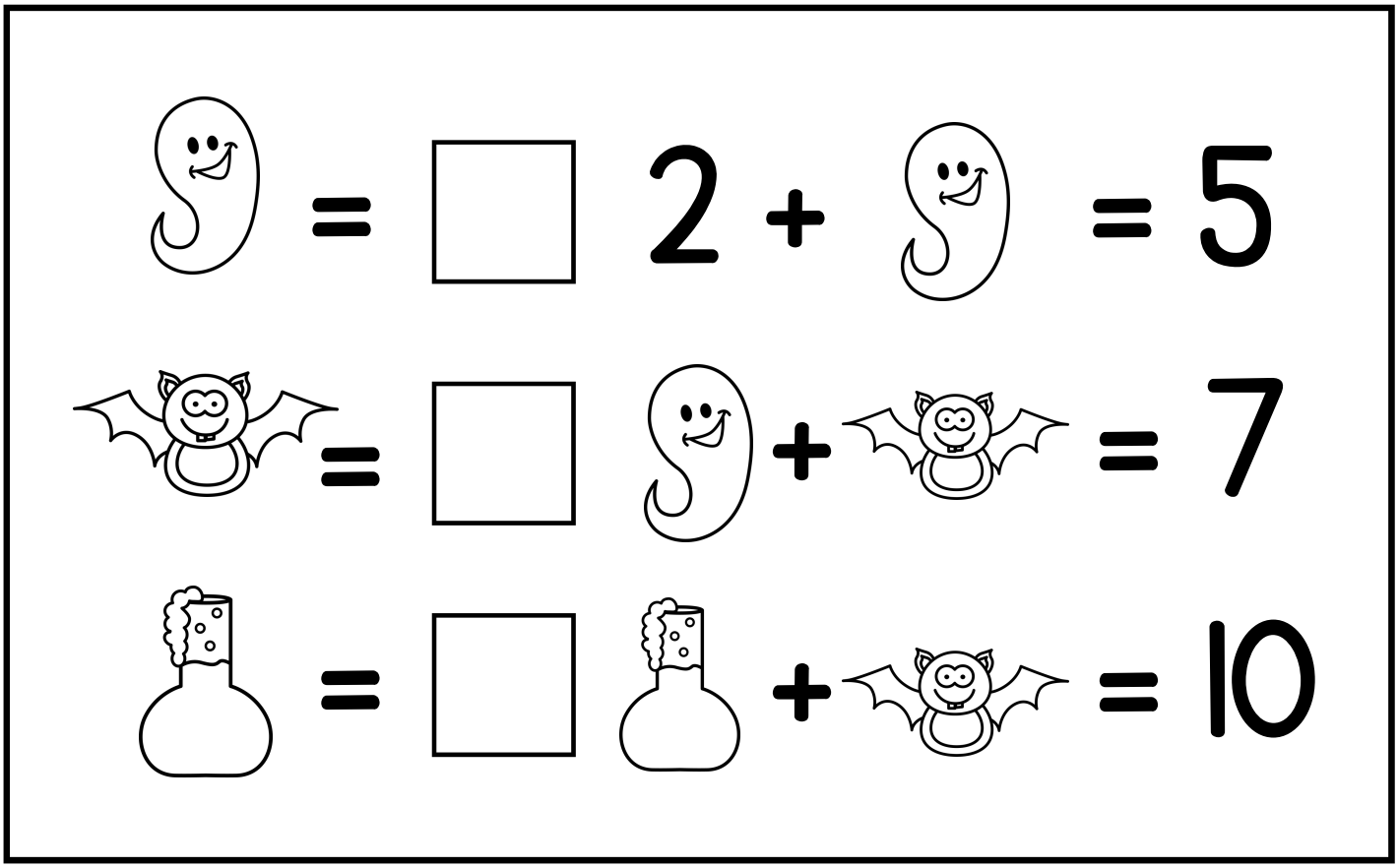

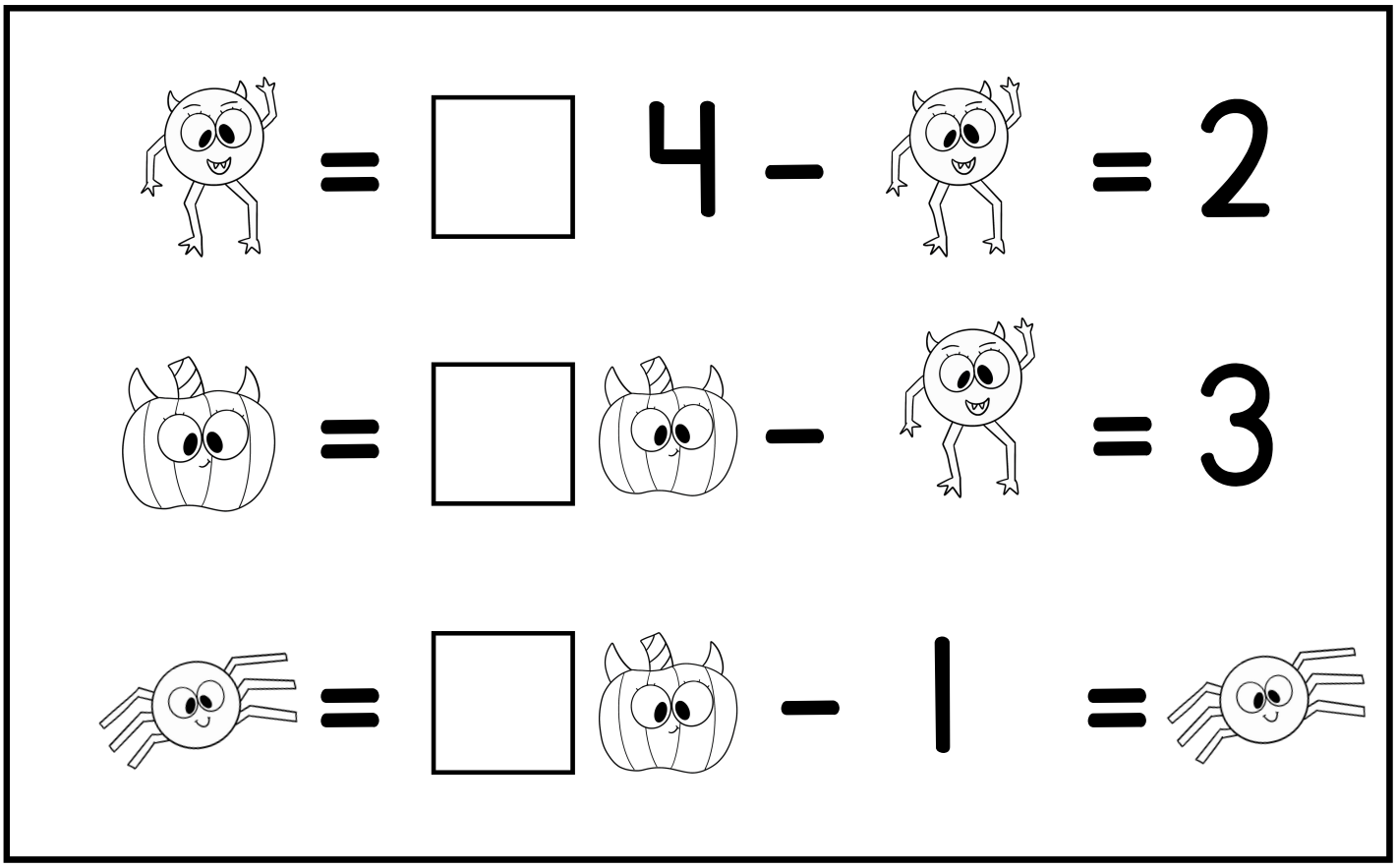

Varje bild motsvarar ett tal. Skriv talet.