Första formboken

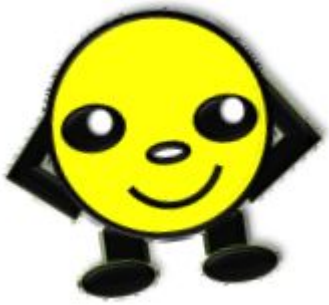

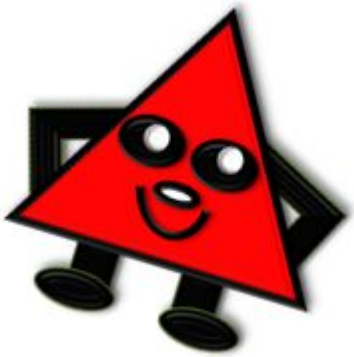

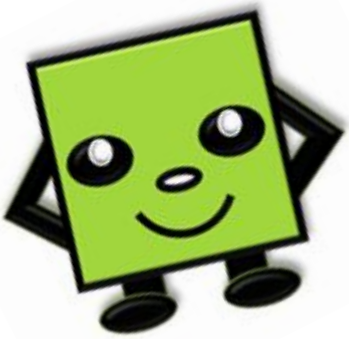

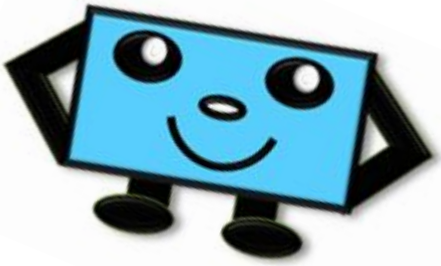

Namn: _____

LINDA LÄRAREN

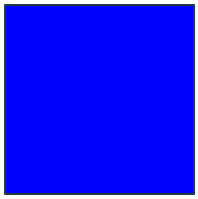

kvadrat

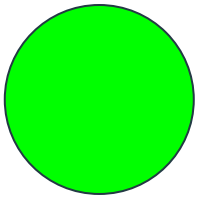

cirkel

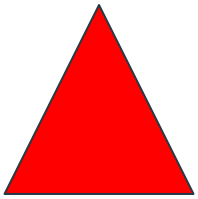

triangel

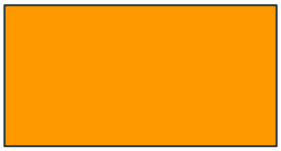

rektangel

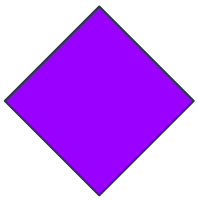

romb

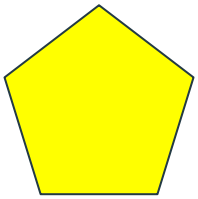

pentagon

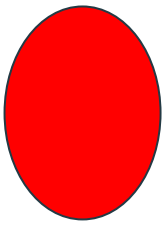

oval

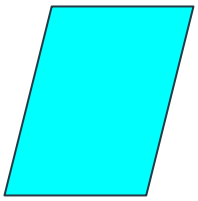

parallellogram

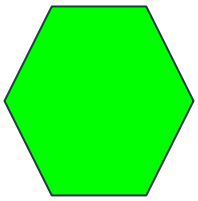

hexagon

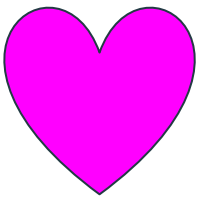

hjärta

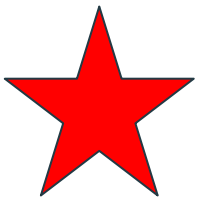

stjärna

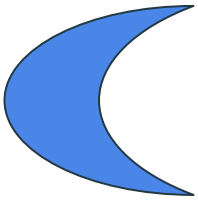

halvmåne

triangel

hjärta

oval

parallellogram

kvadrat

stjärna

cirkel

halvmåne

pentagon

romb

rektangel

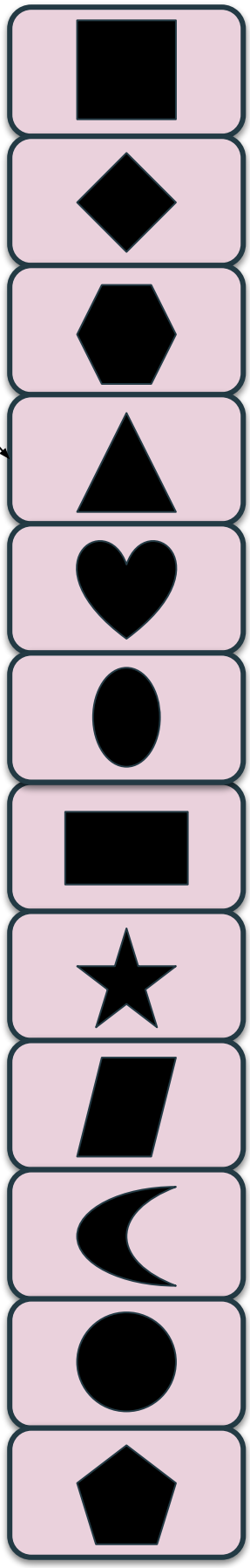

hexagon

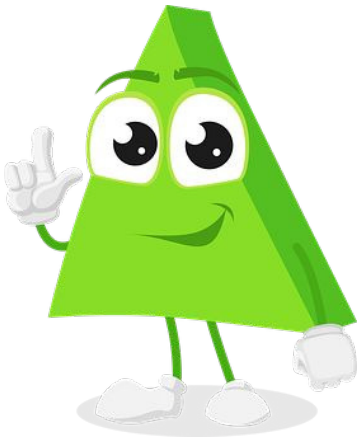

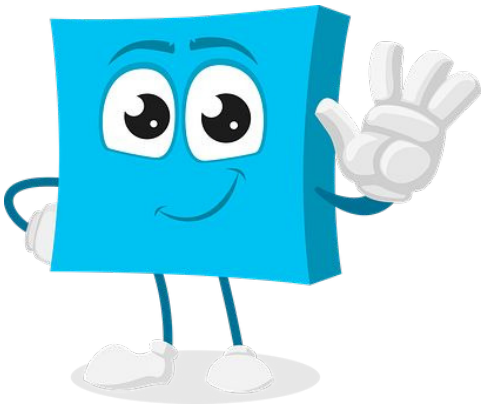

triangel

Rita en triangel.

En _____ har
_ sidor och _ hörn.

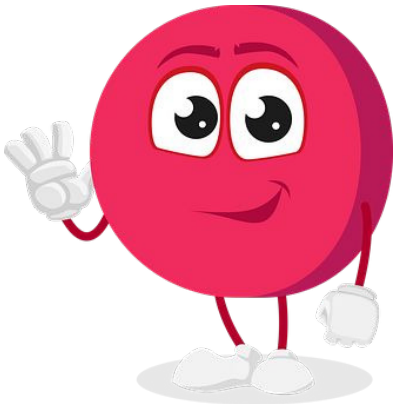

kvadrat

Rita en kvadrat.

En _____ har
_ sidor och _ hörn.

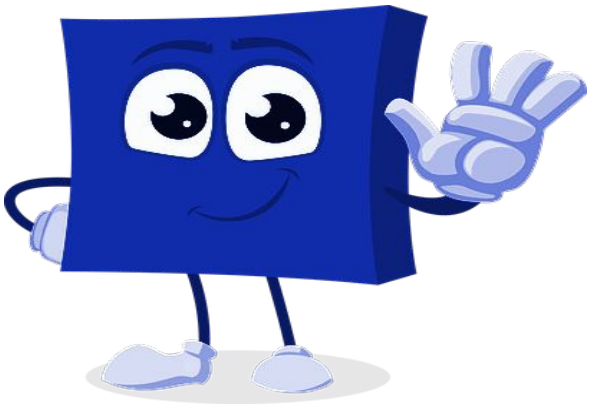

cirkel

Rita en cirkel.

En _____ har
_ sidor och _ hörn.

rektangel

Rita en rektangel.

En _____ har
_ sidor och _ hörn.

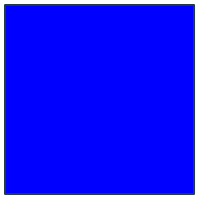

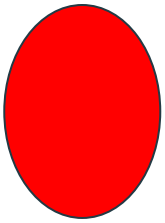

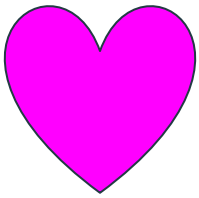

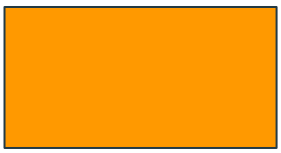

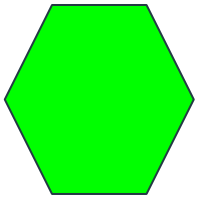

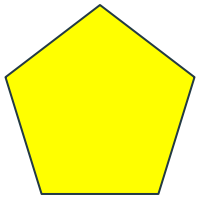

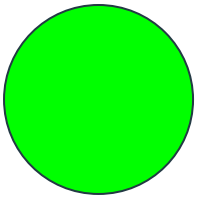

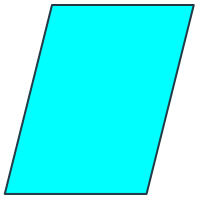

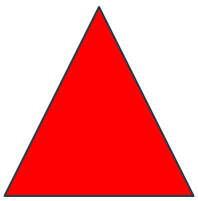

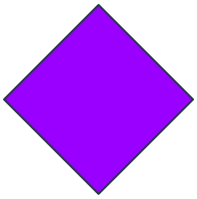

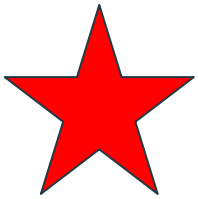

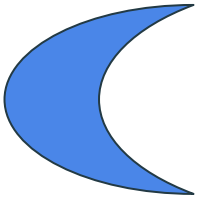

Räkna formerna och fyll i stapeldiagrammet.

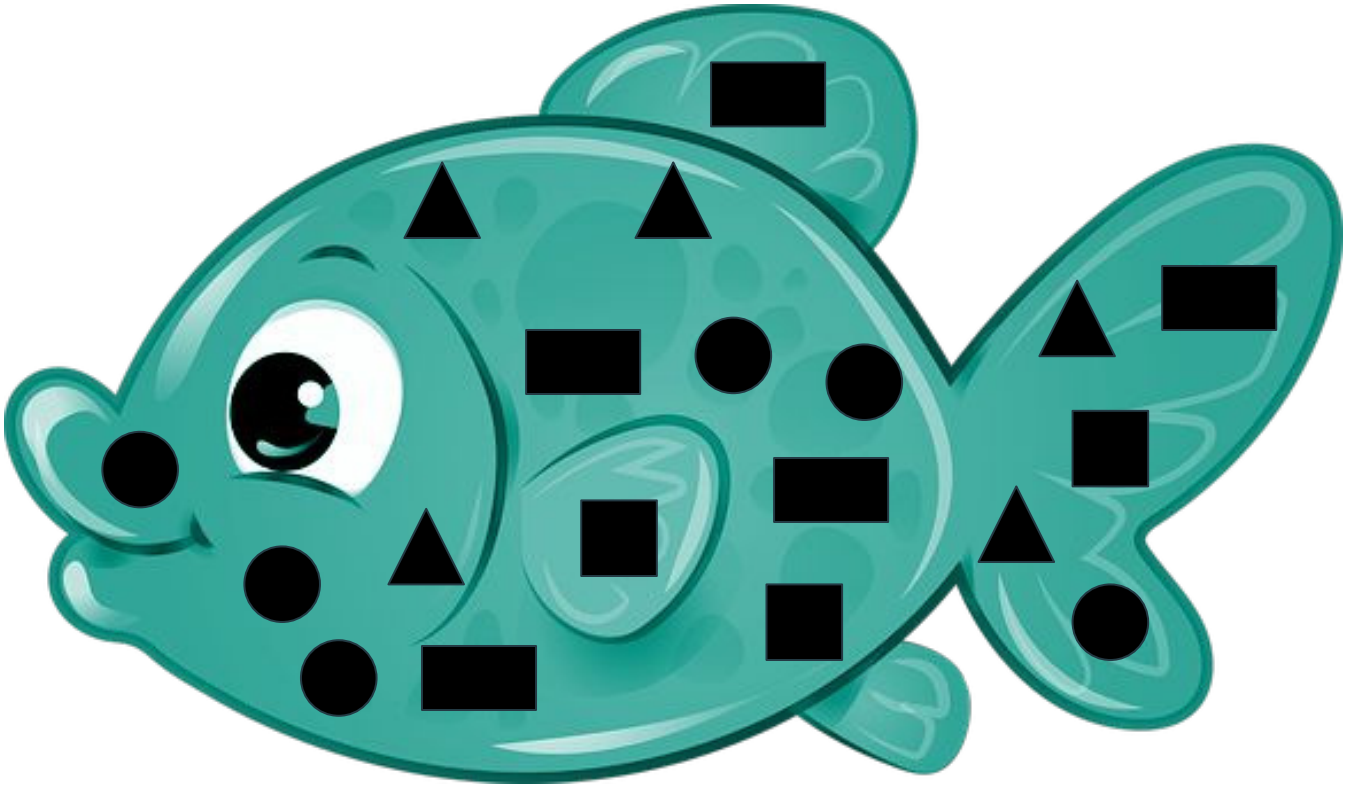

	triangel	kvadrat	cirkel	rektangel
6				
5				
4				
3				
2				
1				

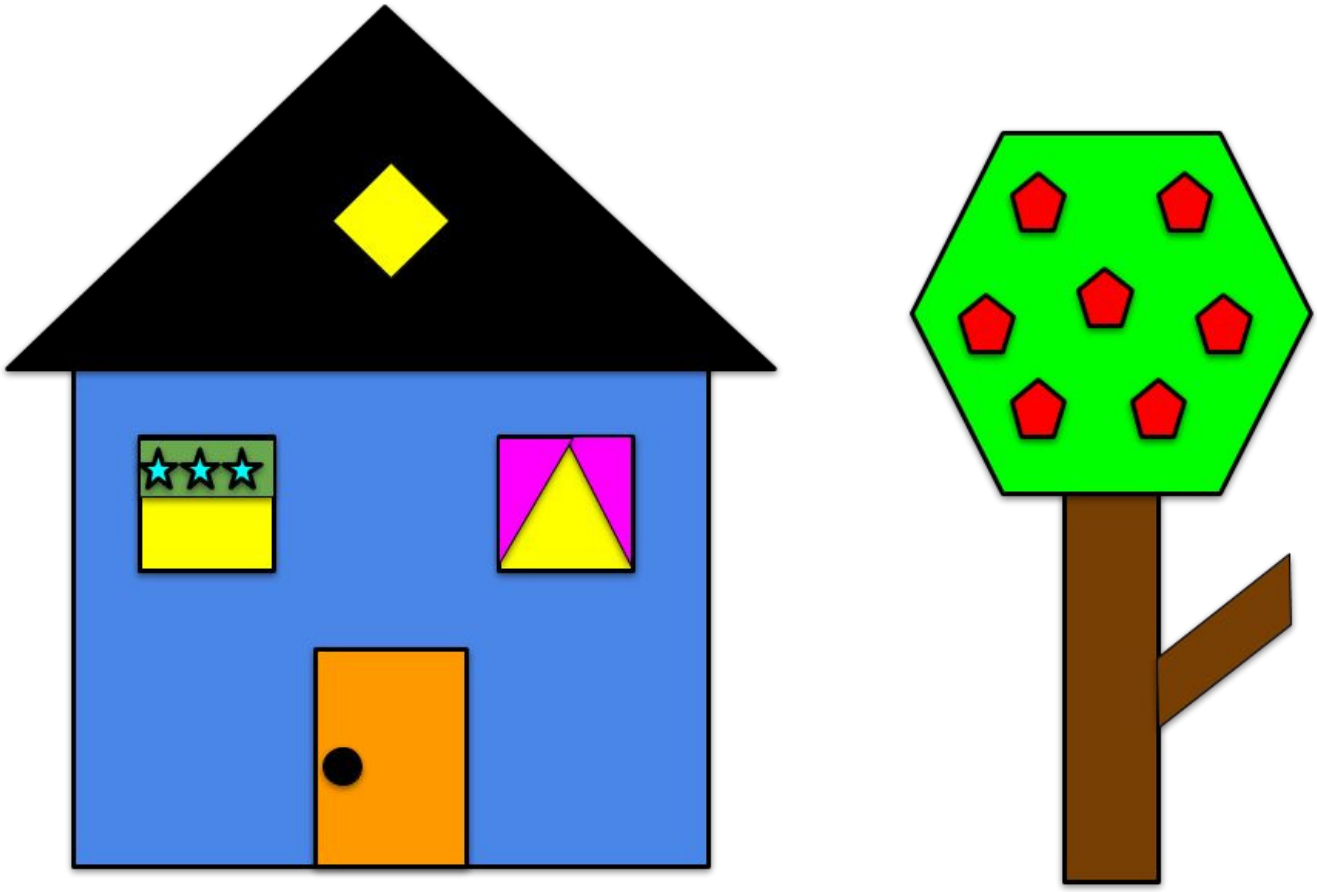

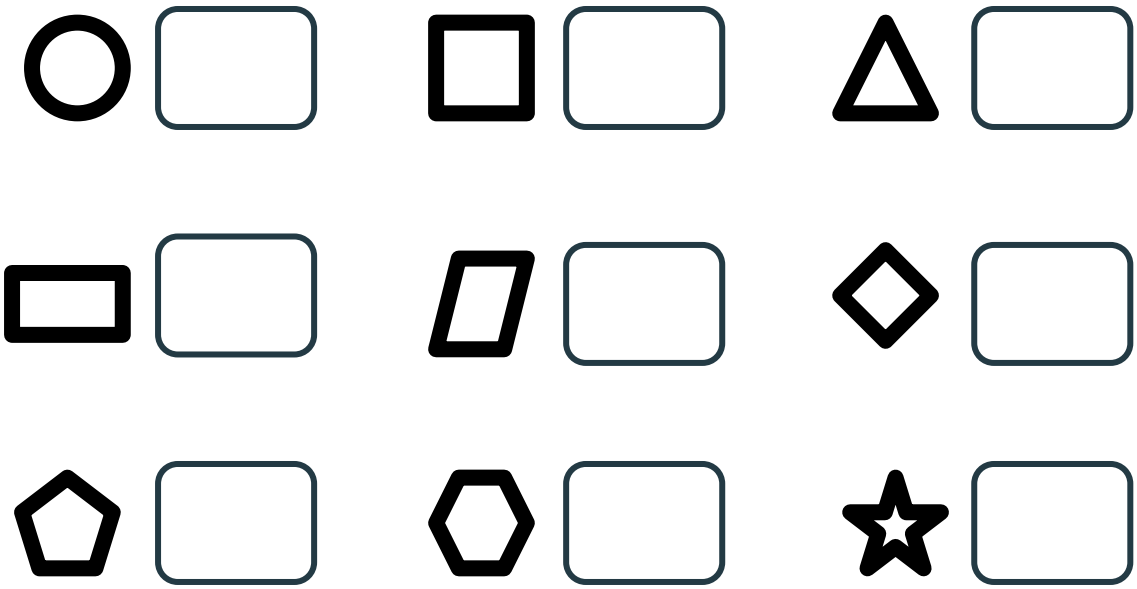

Hur många av varje form kan du hitta?